Name_____ Score _____

Number Line Addition to 10

Example	
4 + 2	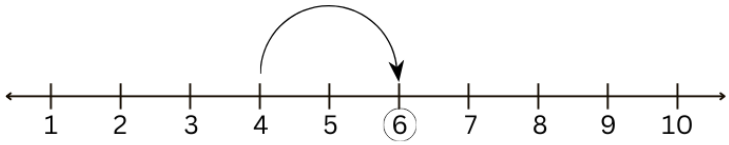

Use the number lines to solve each addition problem and circle the correct answer.

3 + 4 = ☐

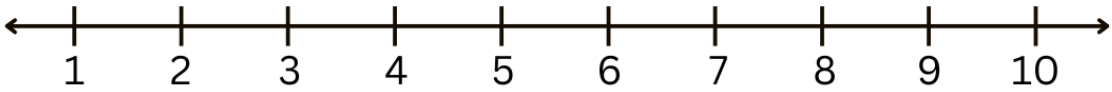

4 + 5 = ☐

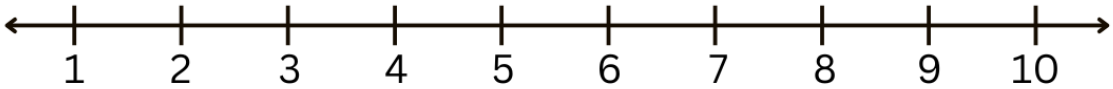

3 + 1 = ☐

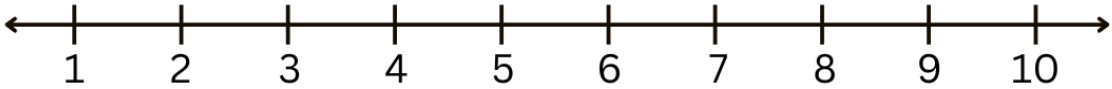

2 + 5 = ☐

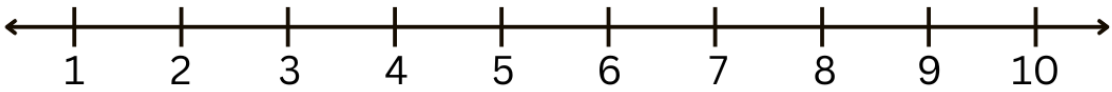

3 + 6 = ☐

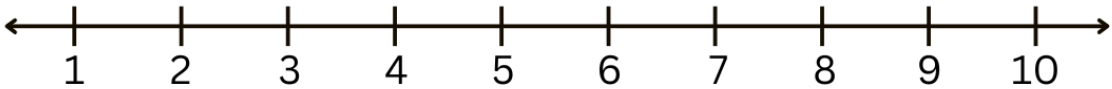

5 + 1 = ☐

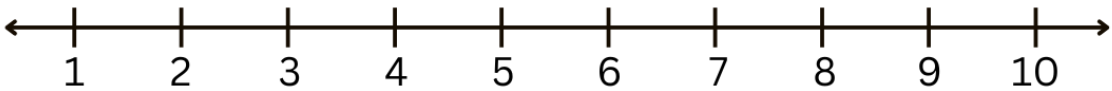

5 + 5 = ☐

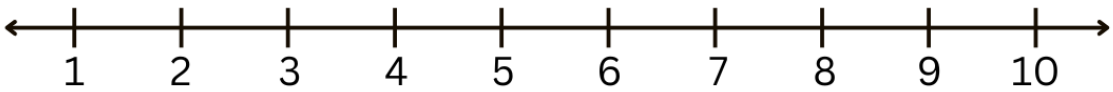

©Bookandpencil.com